
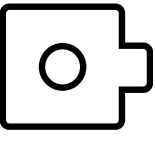



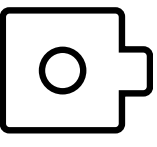




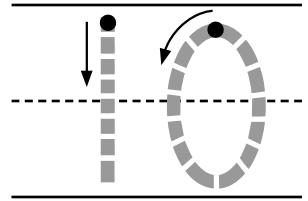


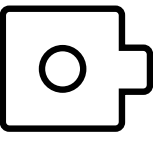
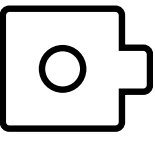
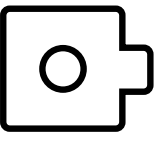

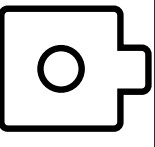
Ten

1

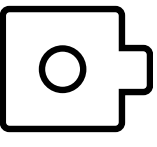
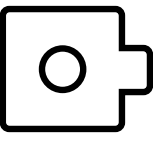
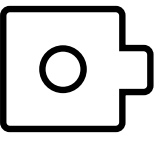

					
					



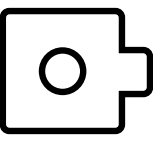
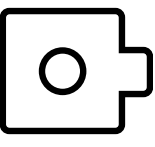
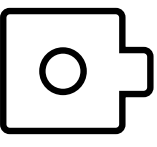
2

3

4

Directions: **1** Count the cubes. Write the number. **2–4** Place more cubes in the ten-frame to make 10. Draw the cubes. Write the number.