Name _____ Date _____

Enrichment 21.1

Twins

Each citizen of Decimal Town knows someone in Fractionville that looks the same as him or her in pictures. Look at the table below. In the left column is a citizen of Decimal Town. The middle column is a picture of that citizen and the third column is a citizen of Fractionville that looks the same as the citizen of Decimal Town. Complete the table by filling in the decimal, the picture, or the fraction. Each row should show three equal amounts.

Decimal Town	Picture	Fractionville
0.1	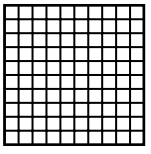	
	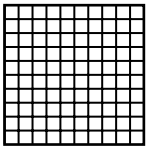	$\frac{3}{10}$
	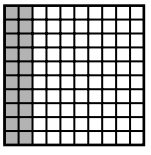	
	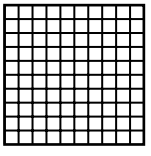	$\frac{75}{100}$
0.08	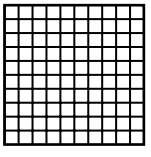	
	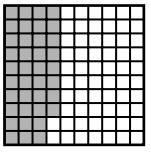	

Copyright © Houghton Mifflin Company. All rights reserved.