Name _____ Date _____

Practice 16.2

Rays and Angles

Name each angle in three ways. Then classify the angle as *acute, obtuse, right,* or *straight.*

1.

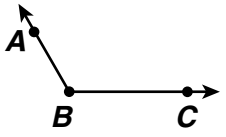

_____

2.

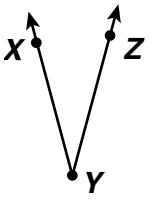

_____

3.

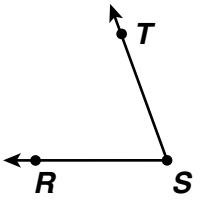

_____

4.

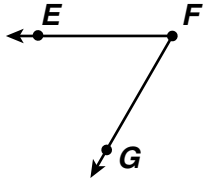

_____

5.

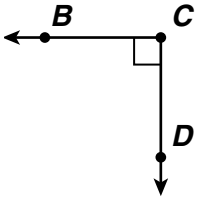

_____

6.

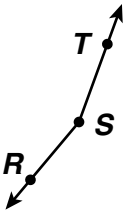

_____

Write the time that is shown by the given type of angle.

7.

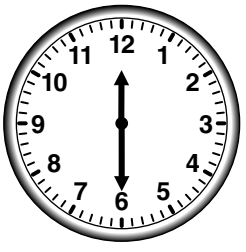

straight angle

_____

8.

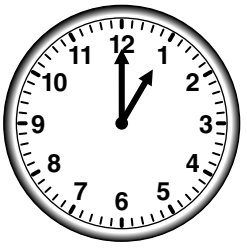

acute angle

_____

9.

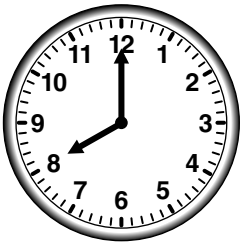

obtuse angle

_____

10.

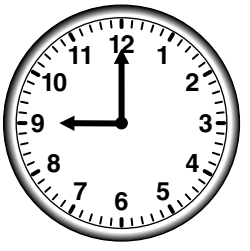

right angle

_____

Test Prep

11.

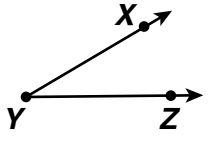

What kind of angle is shown?

A acute **C** obtuse

B straight **D** right

12.

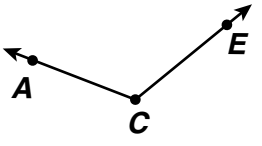

Name the angle shown in three ways.

_____

Copyright © Houghton Mifflin Company. All rights reserved.