Name _____ Date _____

Practice 16.1

Points, Lines, and Line Segments

Use words and symbols to name each figure.

1. 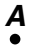

_____

2. 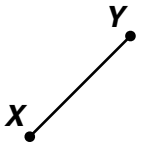

_____

3. 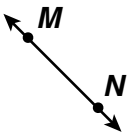

_____

4. 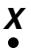

_____

Write *parallel, intersecting,* or *perpendicular* to best describe the relationship between each pair of lines.

5. 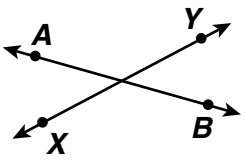

_____

6. 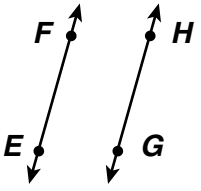

_____

7. 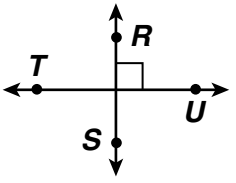

_____

Draw an example of each.

8. horizontal line *XY*

_____

9. parallel lines $\overleftrightarrow{AB}$ and $\overleftrightarrow{CD}$

_____

10. line segment *MN*

_____

Test Prep

11.

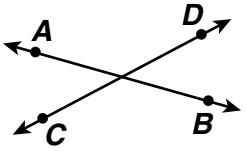

Which best describes the lines $\overleftrightarrow{AB}$ and $\overleftrightarrow{CD}$?

A parallel **C** point

B intersecting **D** perpendicular

12. Can two lines intersect and be perpendicular? Draw a picture to explain.

_____

Copyright © Houghton Mifflin Company. All rights reserved.

Use with text pages 404–406.