Name _____ Date _____

Homework 19.1

Compare Fractions

Compare. Write > or < for each ◯.

$\frac{1}{6}$ ◯ $\frac{1}{5}$

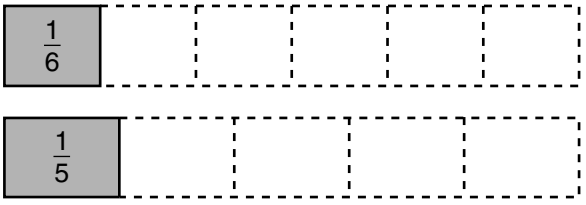

You can use fraction strips.

$\frac{1}{6} < \frac{1}{5}$

1.

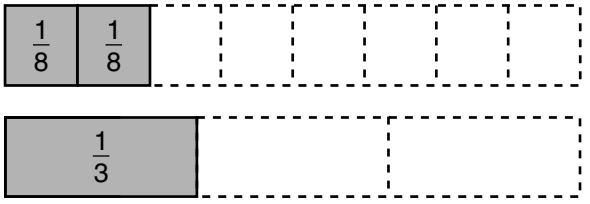

$\frac{2}{8}$ ◯ $\frac{1}{3}$

2.

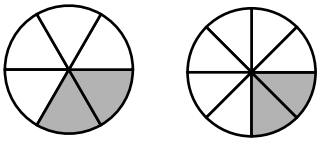

$\frac{2}{6}$ ◯ $\frac{2}{8}$

3.

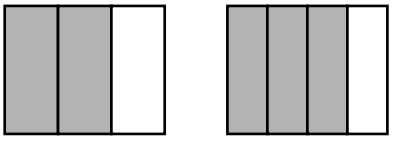

$\frac{2}{3}$ ◯ $\frac{3}{4}$

Compare. Write > or < for each ◯. Use fraction strips or a number line if needed.

4. $\frac{1}{8}$ ◯ $\frac{1}{4}$

5. $\frac{1}{10}$ ◯ $\frac{2}{6}$

6. $\frac{3}{4}$ ◯ $\frac{1}{6}$

7. $\frac{5}{9}$ ◯ $\frac{2}{9}$

8. $\frac{3}{3}$ ◯ $\frac{2}{3}$

9. $\frac{1}{4}$ ◯ $\frac{2}{4}$

Problem Solving

10. Pam has $\frac{1}{3}$ of her flower garden planted. Jane has $\frac{3}{12}$ of her garden planted. Each garden is the same size. Who has planted more of her flower garden?

_____

Show your work.

Copyright © Houghton Mifflin Company. All rights reserved.